Area

1.

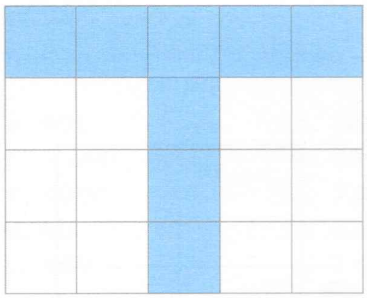

Each square is **1** square centimetre (sq. cm). How many square centimetres are there in each blue shape?

a.

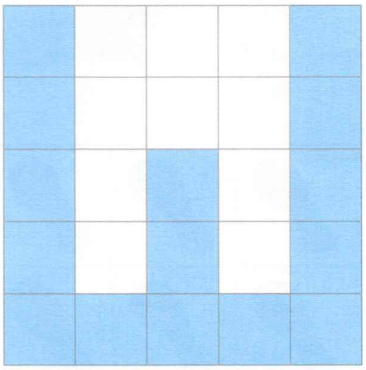

☐ sq. cm

b.

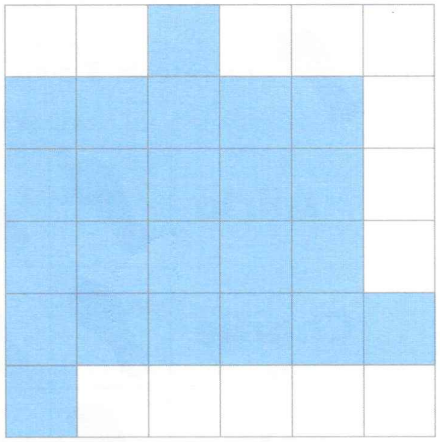

☐ sq. cm

c.

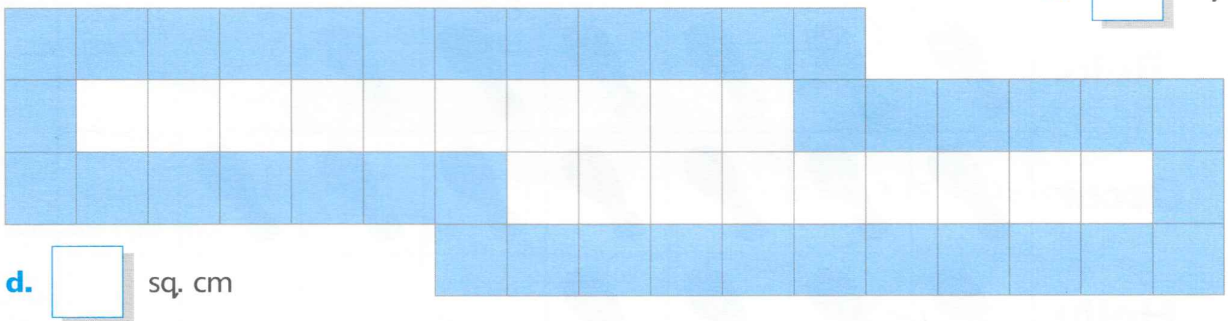

☐ sq. cm

d. ☐ sq. cm

2.

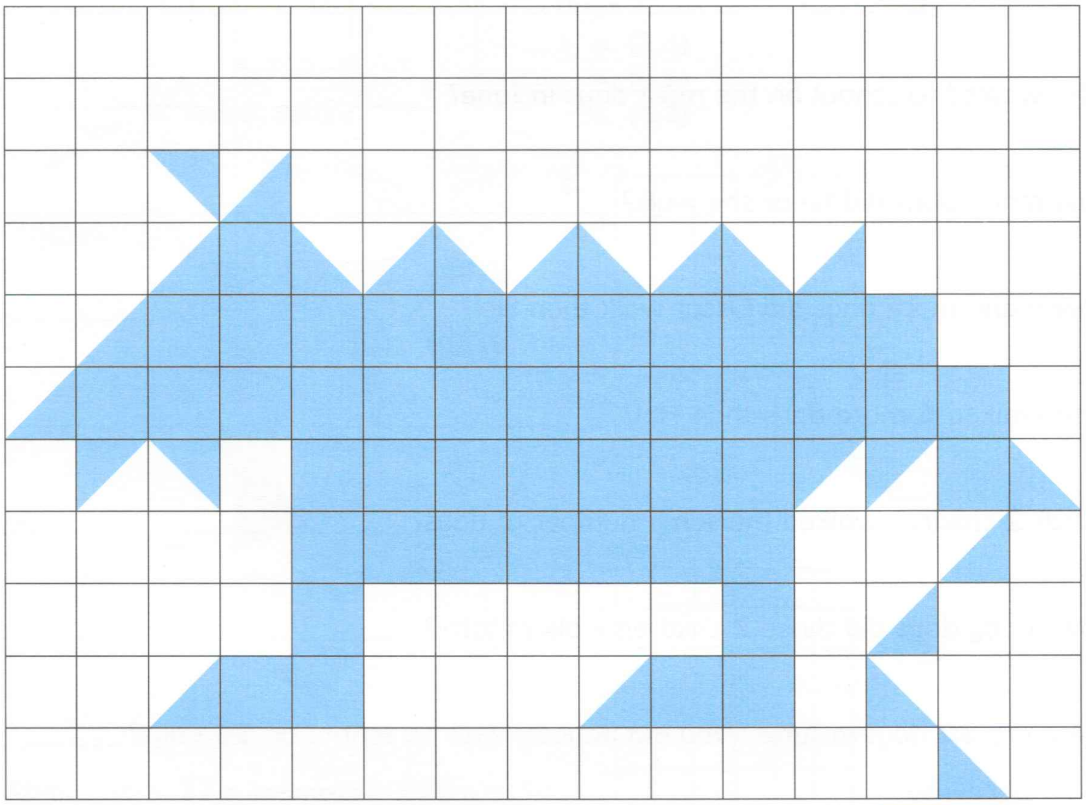

What area is covered by the dinosaur? ☐ sq. cm